RADIANT ENGLISH ACADEMY

NR. RELIANCE TOWNSHIP, PIPLOD, SURAT 7. PHONE: 2721730 / TELE FAX: 0261-2720165

WORK SHEET : 2020-21

Class:	Nursery	Maths	Date:	15/04/2020

Name : _____

Ref : _____/_____/_____/PT

Q. 1. Write the missing Numbers:

1	11	21	31	41
3	13	23	33	43
5	15	25	35	45
7	17	27	37	47
9		29		49
10	20	30	40	50

Q. 2.

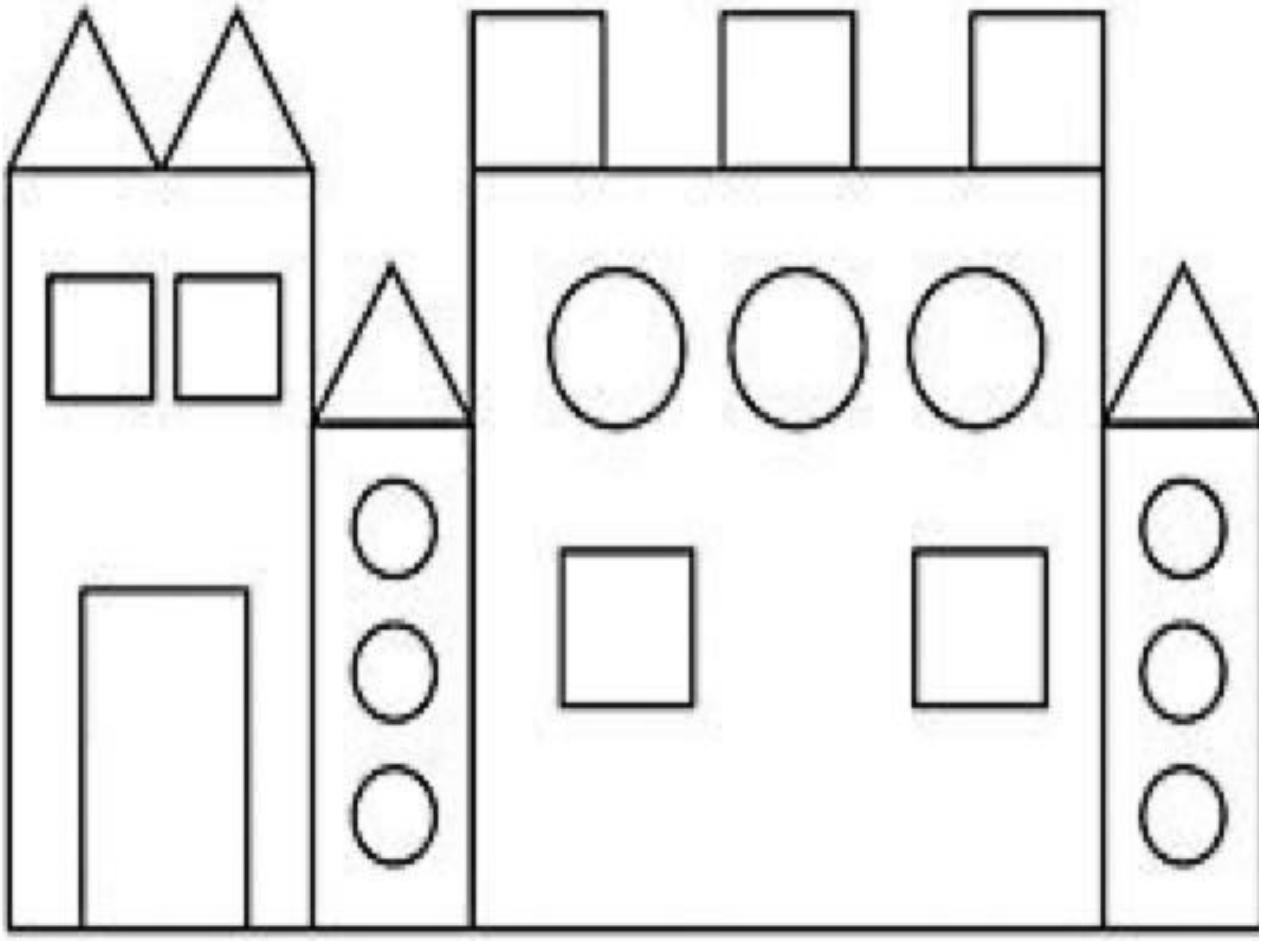

Count the shapes and write the correct number.

□ = _____ △ = _____

○ = _____ ▯ = _____